Rewriting Multiplication Problems

Name:

Express each set as a multiplication problem.

Ex)

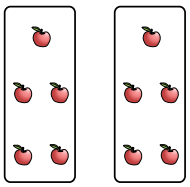

1)

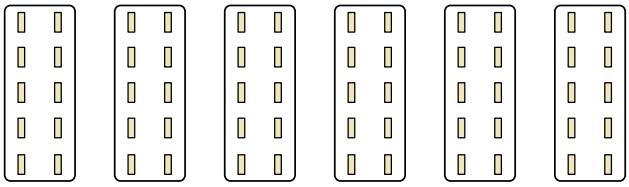

2)

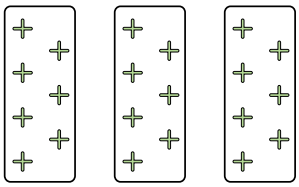

3)

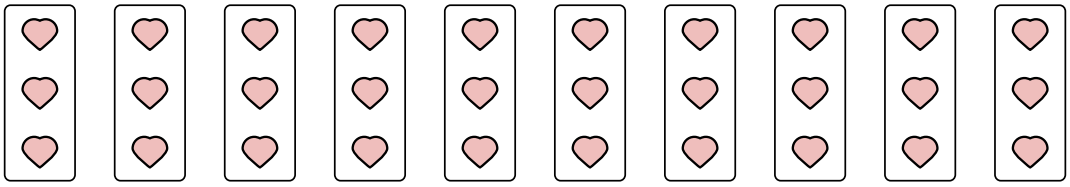

4)

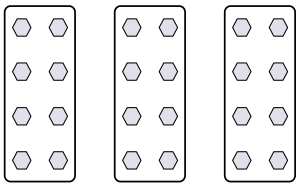

5)

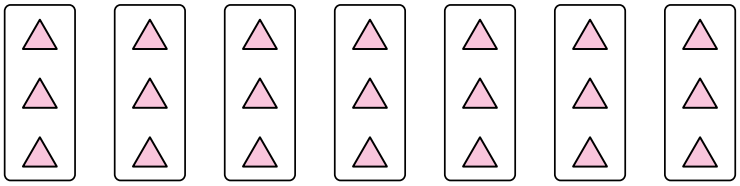

6)

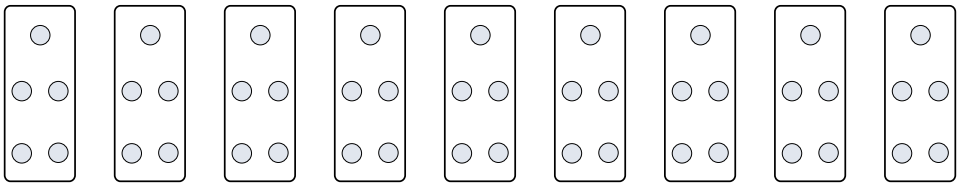

7)

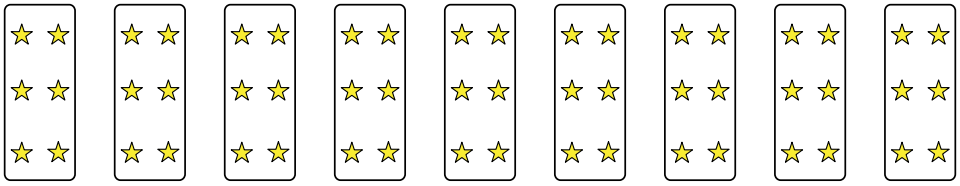

8)

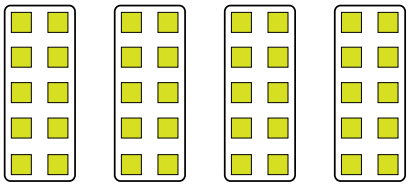

Answers

Ex. 2×5=10

1. _____

2. _____

3. _____

4. _____

5. _____

6. _____

7. _____

8. _____

1-8	88	75	63	50	38	25	13	0

Rewriting Multiplication Problems

Name: **Answer Key**

Express each set as a multiplication problem.

Ex)

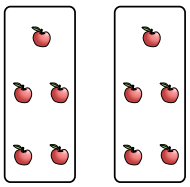

1)

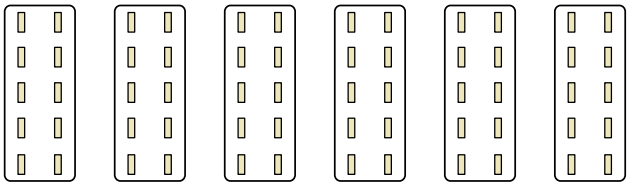

2)

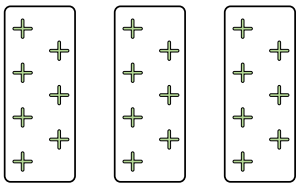

3)

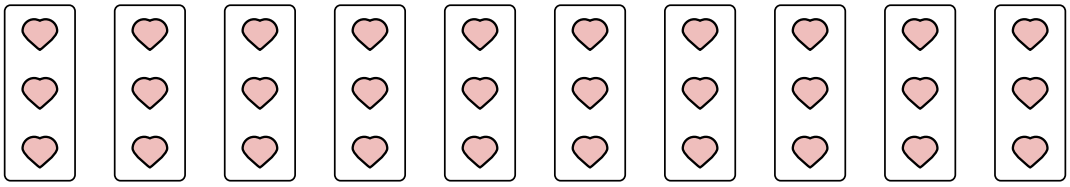

4)

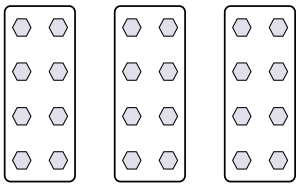

5)

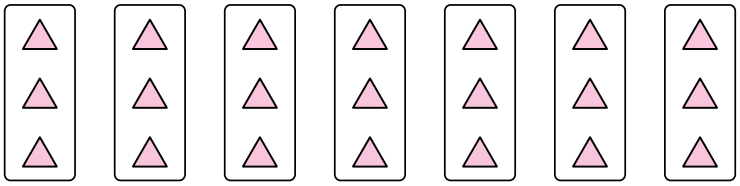

6)

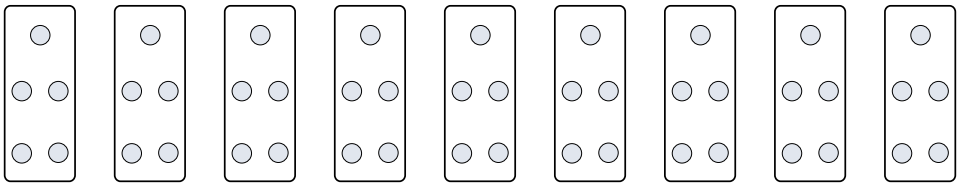

7)

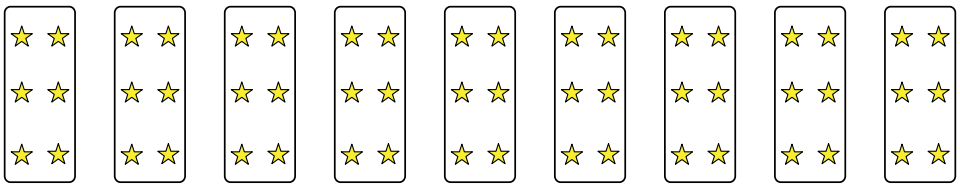

8)

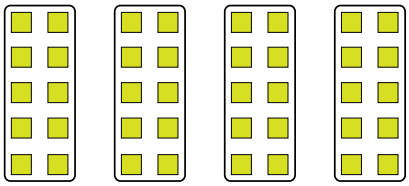

Answers

Ex. 2×5=10

1. 6×10=60
2. 3×7=21
3. 10×3=30
4. 3×8=24
5. 7×3=21
6. 9×5=45
7. 9×6=54
8. 4×10=40

1-8	88	75	63	50	38	25	13	0

Rewriting Multiplication Problems

Name:

Express each set as a multiplication problem.

Ex)

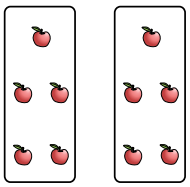

1)

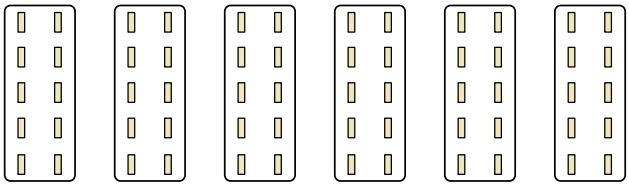

2)

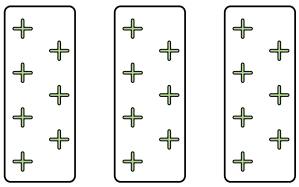

3)

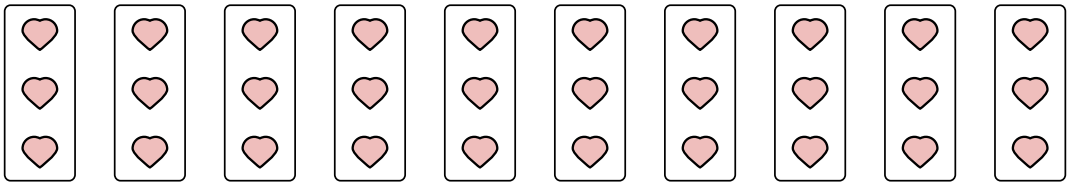

4)

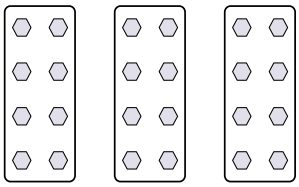

5)

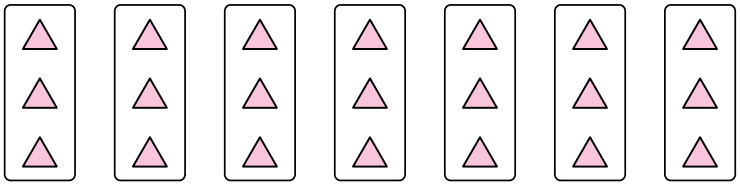

6)

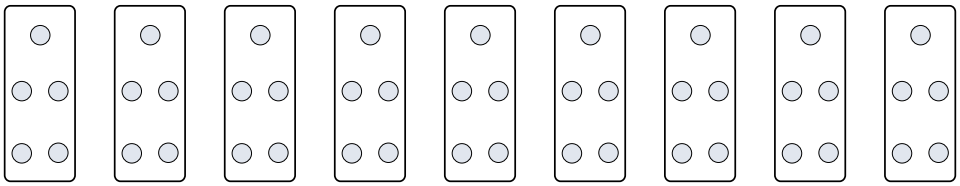

7)

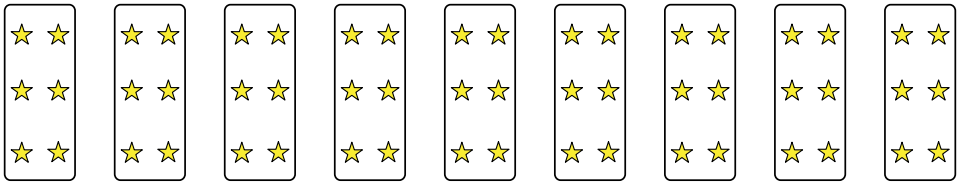

8)

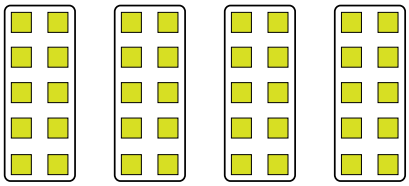

Answers

Ex. 2×5=10

1. _____

2. _____

3. _____

4. _____

5. _____

6. _____

7. _____

8. _____

1-8	88	75	63	50	38	25	13	0